MAPLE
ONLINE LEARNING

MATHS SKILLS CHECK YEAR 4

How to complete this skills check:

1. Find a quiet place so you can concentrate.
2. You will need a pencil and a rubber.
3. You have 20 minutes to complete this.
4. Work as quickly and as carefully as you can.
5. Remember to use workings out if you need to.

Maths Operations:

1. 28 + 21 =
2. 388 + 134 =
3. 70 - 19 =
4. 565 - 129 =
5. 36 ÷ 9 =
6. 372 ÷ 3 =
7. 12 x 11 =
8. 7 x 35 =

Proportion:

9. What is 59% as a fraction?
10. Work out $\frac{1}{5}$ of £30.00 £
11.

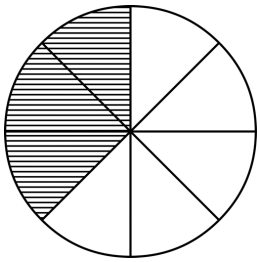

What fraction has been shaded below?

12. What is $\frac{1}{2}$ as a decimal?
13. What is $\frac{4}{7}$ of 21?

Shape & Measurement Questions

14. How many years are in a century?

15. Convert 3 metres into centimetres.

16. Convert 5kg into grams.

17.

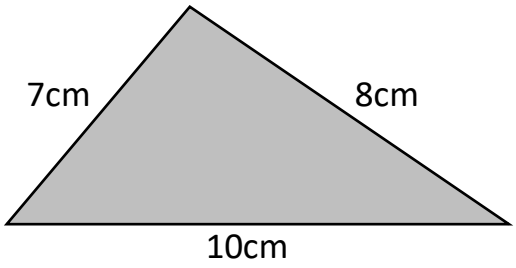

Look at the triangle below.
What is the perimeter of the shape?

cm

18. How many degrees is there in a full turn?

19. How many faces does a cube have?

20.

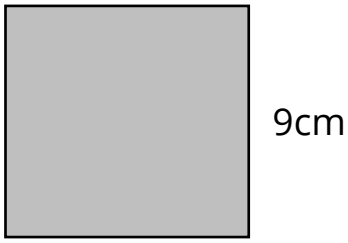

What is an area of a square with one side that is 9cm?

cm^2

21. Calculate 63km + 34km

22. 11 weeks is how many days?

Problem Solving

23. Sally has a rectangular garden measuring 12m by 4m. What is the area of her garden?

24. Harry bought some new trainers on sale. They normally cost £70.00 but he got 50% off. How much did he pay?

25. How many sides would 2 pentagons and one octagon have?

END OF SKILLS TEST

Parent Answers:

1. 49
2. 522
3. 51
4. 436
5. 4
6. 124
7. 132
8. 245
9. $\frac{59}{100}$
10. £6.00
11. $\frac{3}{8}$
12. 0.5
13. 12
14. 100 years
15. 300 cm
16. 500g
17. 25cm
18. 360°
19. 6 faces
20. $81\ cm^2$
21. 97 km
22. 77 days
23. $48m^2$
24. £35.00
25. 18 sides

Join Maple for Free!

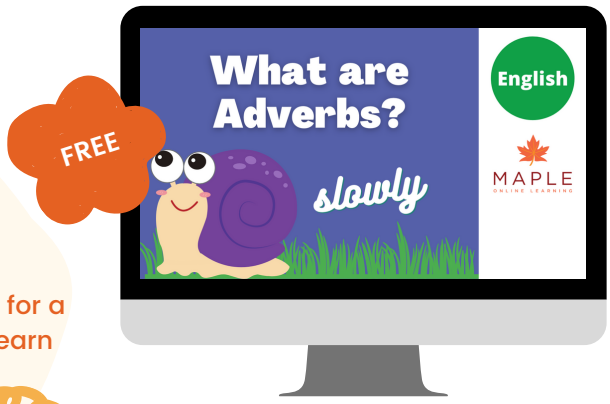

If you like our resources, join for a free trial and learn even more!

www.mapleonlinelearning.com